**1.-**

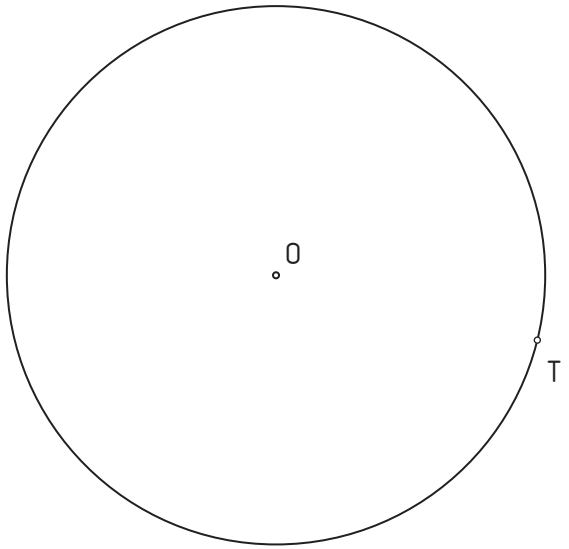

Trace two circumferences with **radius 15 mm**, tangent to given one on **T**.

**2.-**

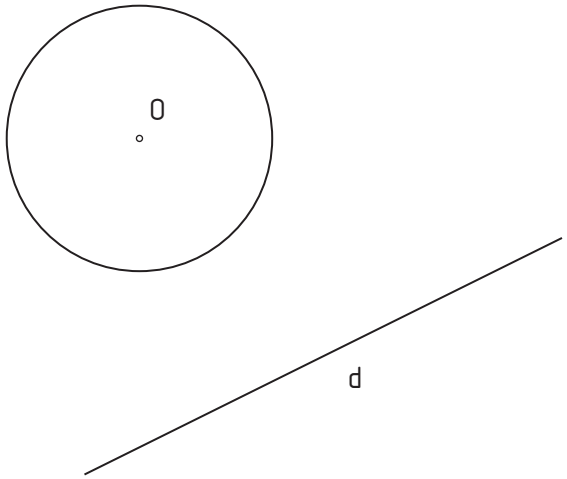

Draw two tangent lines to given circumference, parallel to direction **d**.

**3.-**

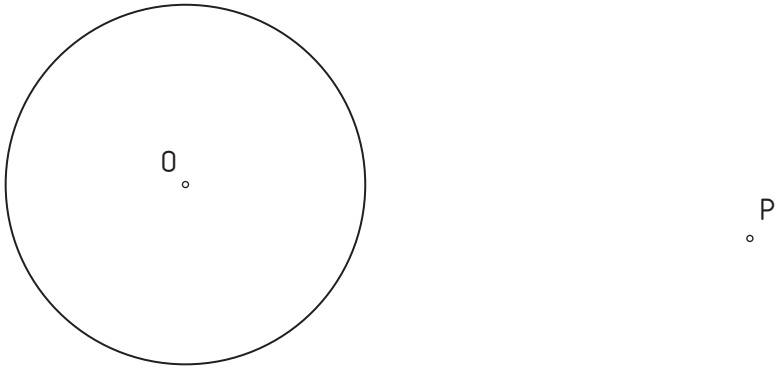

Trace two tangent lines to circumference **O** from outer point **P**.

**4.-**

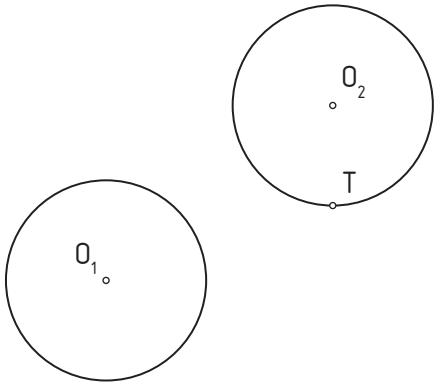

Draw two tangent, concentric circumferences to given ones **O** and **$O_1$** (they have the same radius). **T** is one of the tangent dots.

07 TANGENCIES 4

Name and Surname: Group:

tgpooley